Rozwój dziecka

LICZYMY PIENIĄDZE 1

KTO MA WIĘCEJ PIENIĘDZY?

Policz, ile pieniędzy ma każde dziecko i napisz obok uzyskaną kwotę.
Pokoloruj to dziecko, które ma więcej pieniędzy.

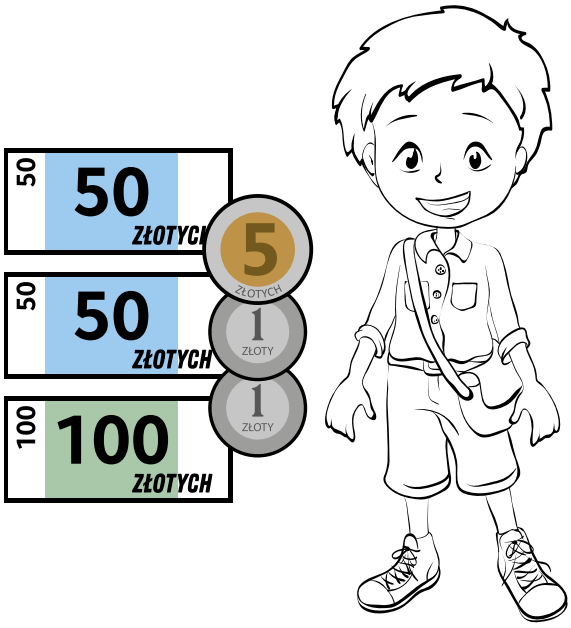

zł

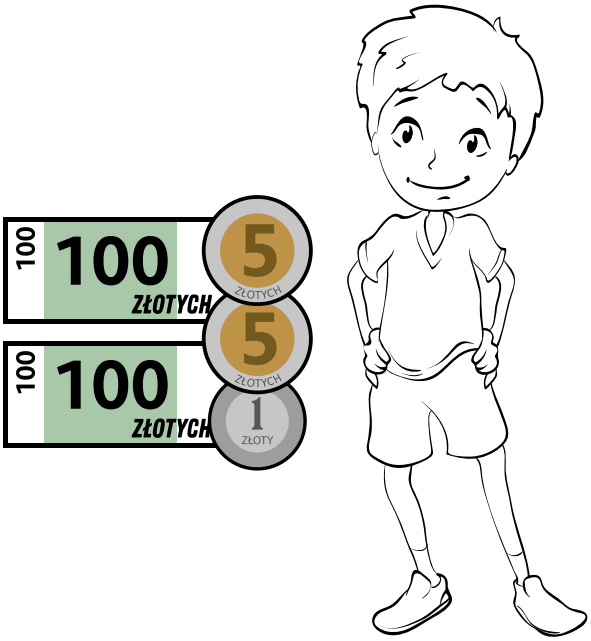

zł

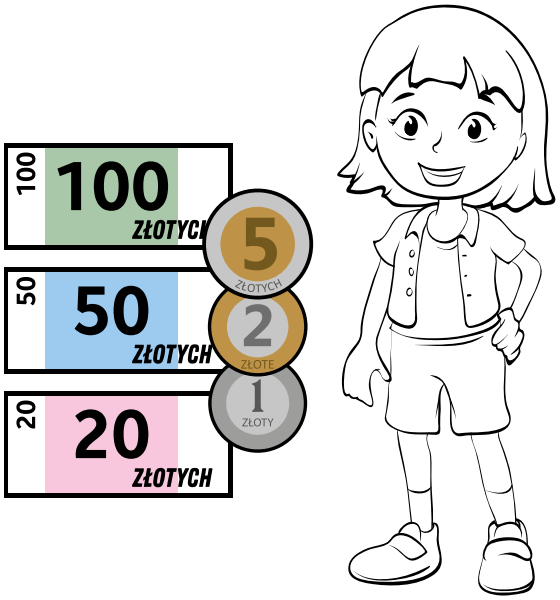

zł

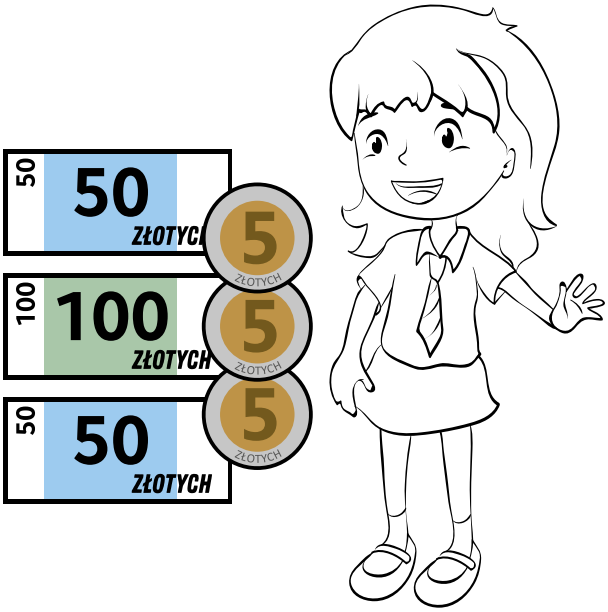

zł

Copyright 2019 childdevelop.pl
Zabronione jest powielanie lub jakiekolwiek
inne wykorzystanie w celach komercyjnych.